DUMPSQUEEN

Certified Lean Six Sigma Black Belt (CLSSBB)

GAQM CLSSBB

Version Demo

Total Demo Questions: 15

Total Premium Questions: 300

Buy Premium PDF

https://dumpsqueen.com

support@dumpsqueen.com

dumpsqueen.com

QUESTION NO: 1

The English words used for the 5S's are Sorting, Straightening, _____, _____ and Sustaining. (Note: There are 2 correct answers).

A. Shaping

B. Shining

C. Standardizing

D. Signing

ANSWER: B C

QUESTION NO: 2

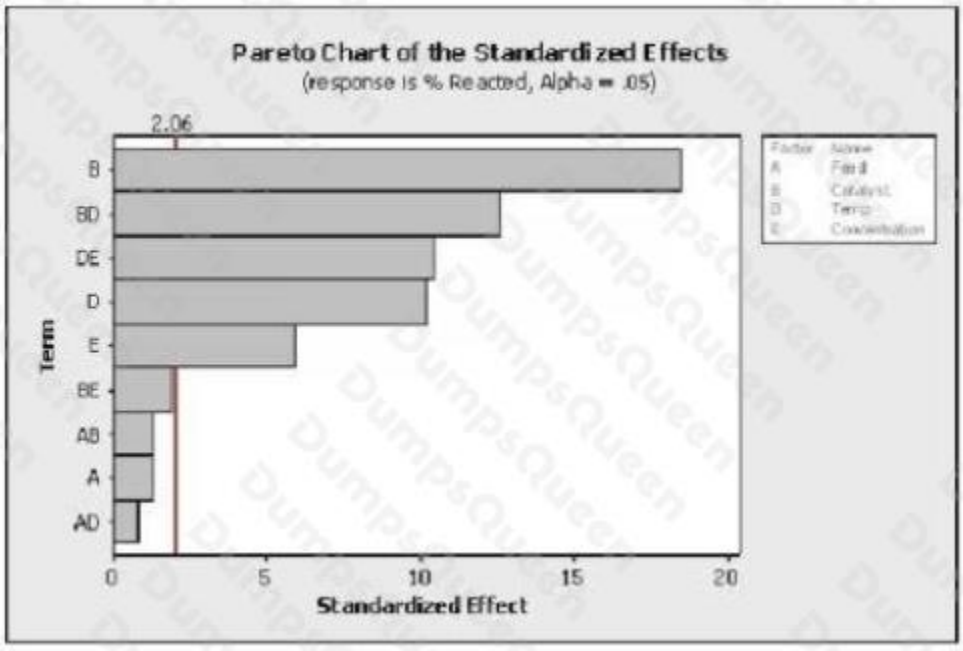

Which statement(s) are correct about the Pareto Chart shown here for the DOE analysis? (Note: There are 2 correct answers).

A. It is unknown from this graph how many factors were in the Experimental Design

B. The factors to keep in the mathematical model are E, D, DE, BD and B with an alpha risk equal to 2.06

C. The effects to keep in the mathematical model are E, D, DE, BD and B with an alpha risk equal to 0.05

D. The factors to keep in the mathematical model with a 5% alpha risk are BE, AB, A and AD

ANSWER: A C

QUESTION NO: 3

An ANOVA used across many dependent variables could increase the Beta risk.

A. True

B. False

ANSWER: B

QUESTION NO: 4

Special Cause Variation falls into which two categories? (Note: There are 2 correct answers).

A. Natural

B. Short term

C. Assignable

D. Pattern

ANSWER: C D

QUESTION NO: 5

Which of these graphs demonstrates conditions which would be sufficient to enable OCAP for the process?

A. Xbar Chart

B. Time Series Chart

C. Neither

D. Both

ANSWER: A

QUESTION NO: 6

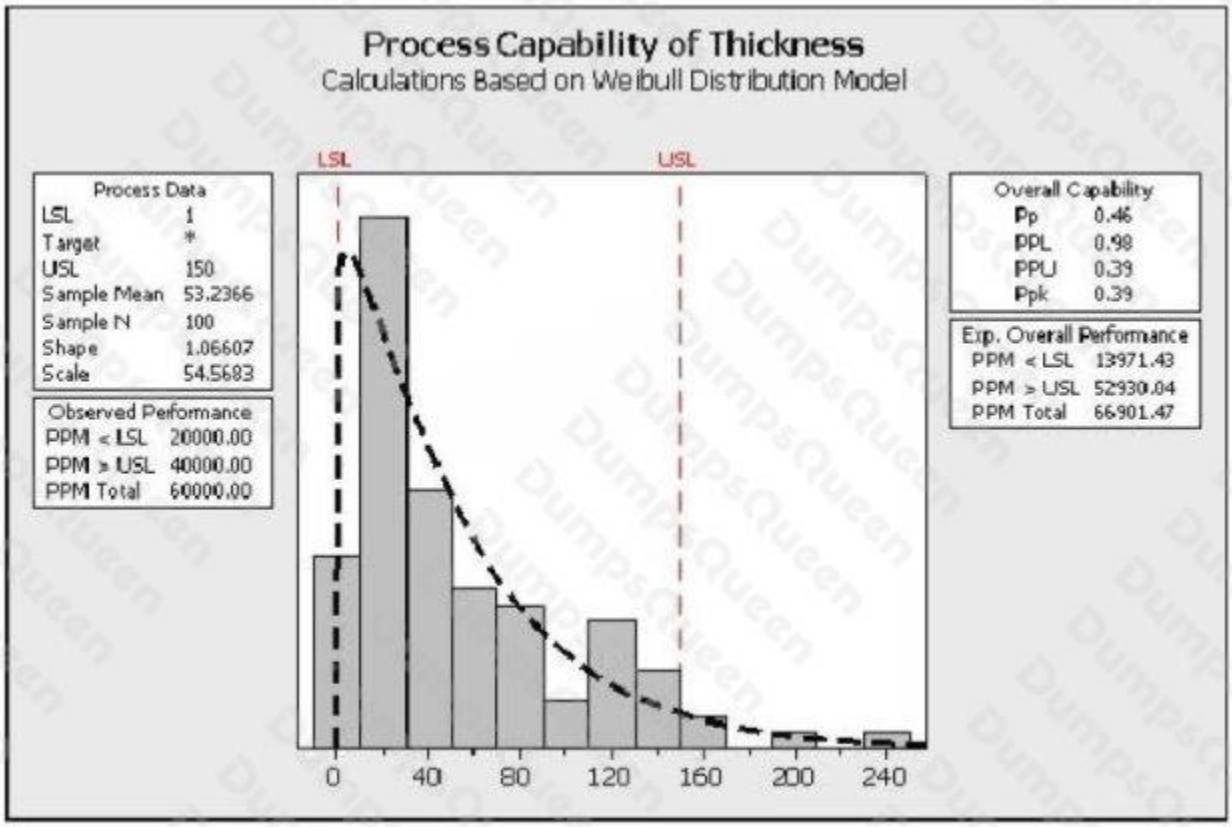

Review the analysis shown here. Which statements are true about the process? (Note: There are 3 correct answers).

A. The initial focus for this project would be to determine why the thicknesses are so frequently too low

B. The majority of the process is closer to the lower specification limit

C. This process is described with the Weibull Distribution

D. The process has more problems with Variation than Centering

E. The process follows a non-normal distribution with the given data

ANSWER: B D E

QUESTION NO: 7

Cost of Poor Quality (COPQ) can be classified as Visible Costs and Hidden Costs. Which of these items is a Visible Cost?

A. Lost Customer Loyalty

B. Time Value of Money

C. Returns

D. Late Delivery

ANSWER: C

QUESTION NO: 8

An operator checks that all boxes being packed contain enough products to fill the box. However, each box getting filled has a different number of products in it. This is a Reproducibility problem, not a Repeatability problem.

A. True

B. False

ANSWER: B

QUESTION NO: 9

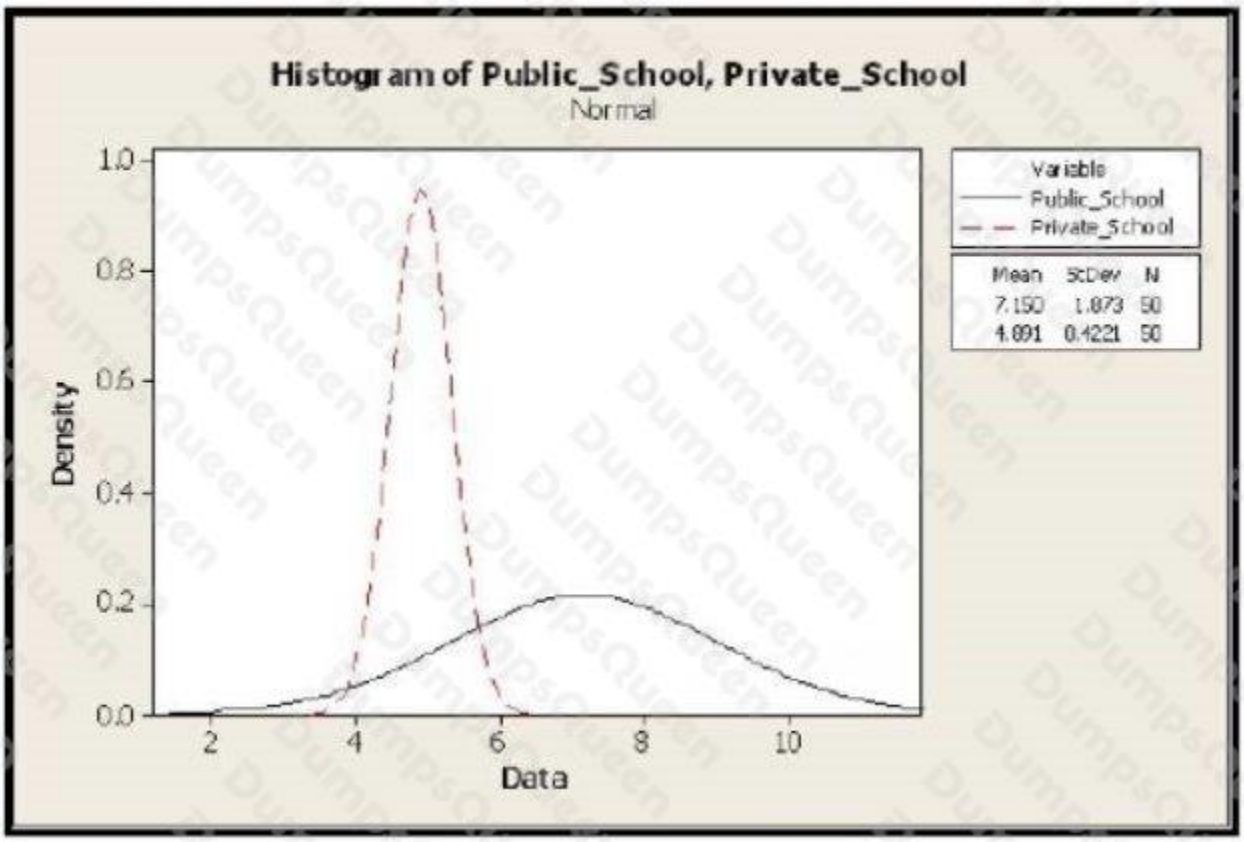

The class score distribution of schools in a metropolitan area is shown here along with an analysis output. Comment on the statistical significance between the Means of the two distributions. Select the most appropriate statement.

Two-sample t for Private_School vs Public_School

	N	Mean	StDev	SE Mean
Private_School	50	4.891	0.422	0.060
Public_School	50	7.15	1.87	0.26

Difference = mu (Private_School) - mu (Public_School)
Estimate for difference: -2.259
99% CI for difference: (-2.985, -1.534)
T-Test of difference = 0 (vs not =): T-Value = -8.32 p-Value = 0.000 DF = 53

A. The two class Means are statistically different from each other

B. The two class Means statistically not different from each other

C. Inadequate information on class Means to make any statistical conclusions

D. A visual comparison shows that class Means are not statistically different

E. A visual comparison shows that class Means are statistically different

ANSWER: A

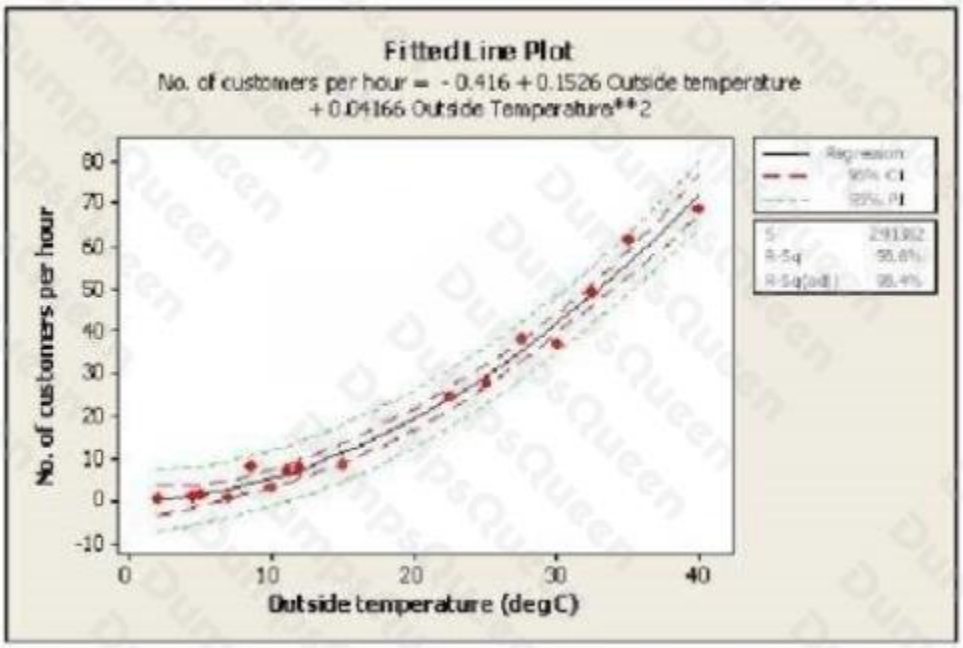

QUESTION NO: 10

Which statement(s) are correct about the Regression shown here? (Note: There are 2 correct answers).

A. The dependent variable is the outside temperature

B. The relationship between outside temperature and number of customers per hour is a Linear Regression

C. The dashed lines indicate with 95% confidence where all of the process data should fall between

D. The dashed lines indicate with 95% confidence the estimate for the Quadratic Regression Line

E. The predicted number of customers per hour is close to 5 if the outside temperature is 10 deg C

ANSWER: D E

QUESTION NO: 11

All the data points that represent the total set of information of interest is called the _____.

A. Population

B. Sample

C. Frame

D. Spread

ANSWER: A

QUESTION NO: 12

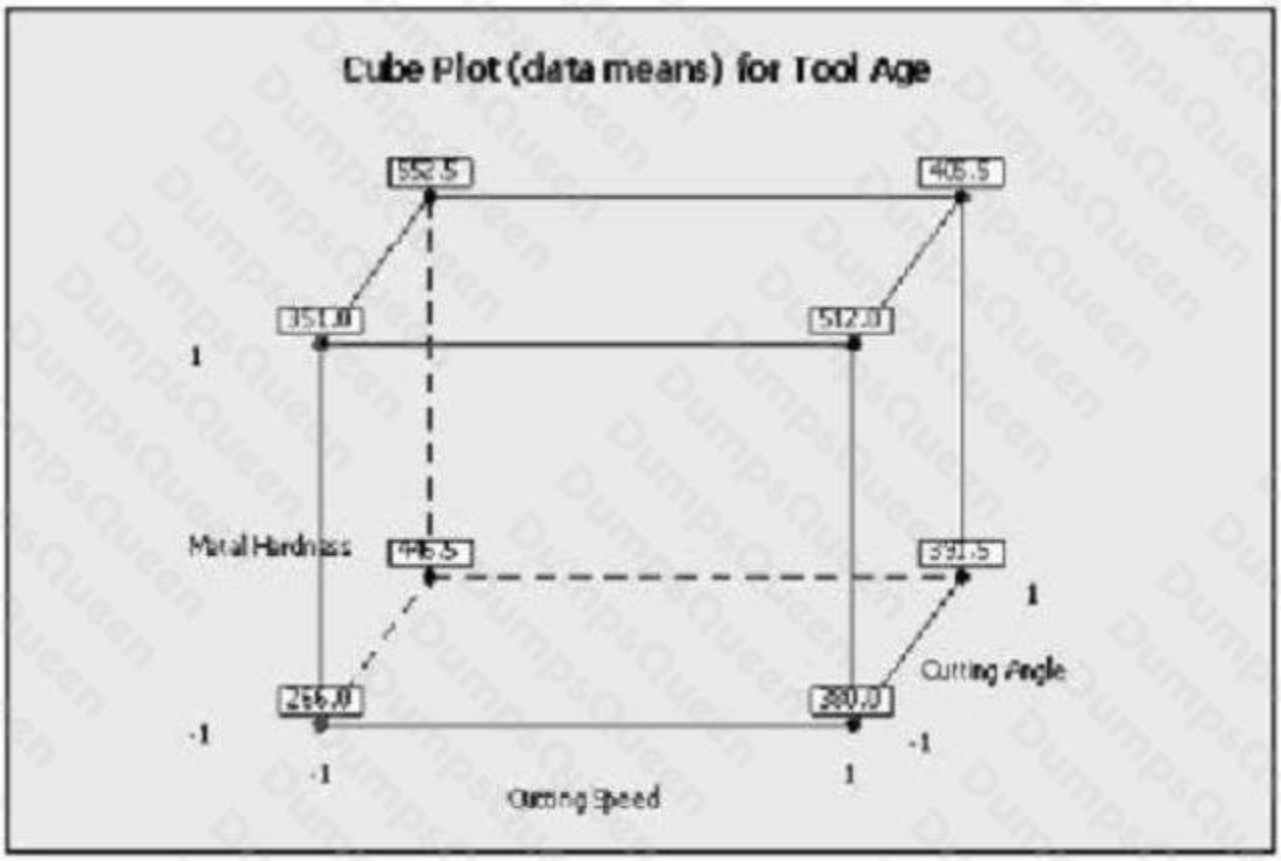

Which statement(s) are correct about the Factorial Plot shown here? (Note: There are 3 correct answers).

A. When the cutting speed increased from low to high level, the tool age increases

B. The coefficient of the metal hardness is positively related to the output of tool age

C. The coded coefficient is lower for cutting speed than the cutting angle related to the output of tool age

D. These plots prove a statistically significance factor with 95% confidence

E. These plots are an example of interaction plots

ANSWER: A B C

QUESTION NO: 13

The Mann-Whitney test is a powerful test and is unique to situations from which of the choices listed? (Note: There are 2 correct answers).

A. Testing the identity of two populations

B. Focuses on equality of the Median of the two populations

C. Less powerful than the traditional “t-test”

D. More widely applicable than the traditional “t-test”

ANSWER: B D

QUESTION NO: 14

For a Normal Distribution as samples size increases the Range in Mean and Standard Deviation decrease relative to the Mean and Standard Deviation of the population.

A. True

B. False

ANSWER: A

QUESTION NO: 15

For the data set shown here which of these statements is/are true?

Grade A	Grade B	Grade C
0.917	1.1	0.63
0.68	0.173	4.17
1.74	0.24	0.6
0.3	0.67	0.84
0.33	6.94	0.22
4.13		

A. Hypothesis Testing of Means or Medians cannot be done since there are an unequal number of observations for the 3 samples

B. A Paired T-test would be applicable for comparing Grade B and Grade A since they follow each other in the data set

C. Grade A has the lowest sample Mean of the 3 samples

D. Grade A has a higher sample Mean than Grade B

ANSWER: C